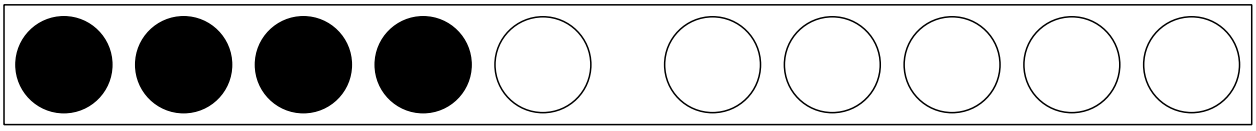

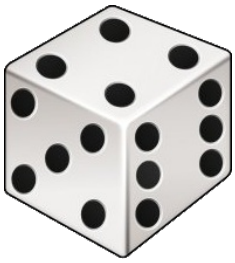

Heft vom Mengenprofi

4

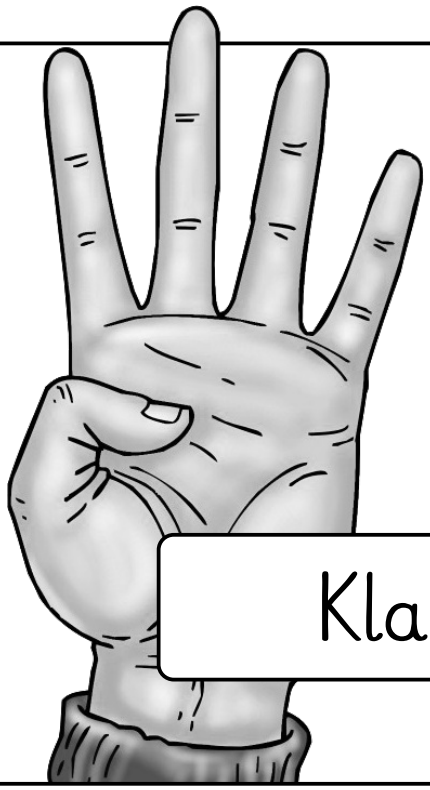

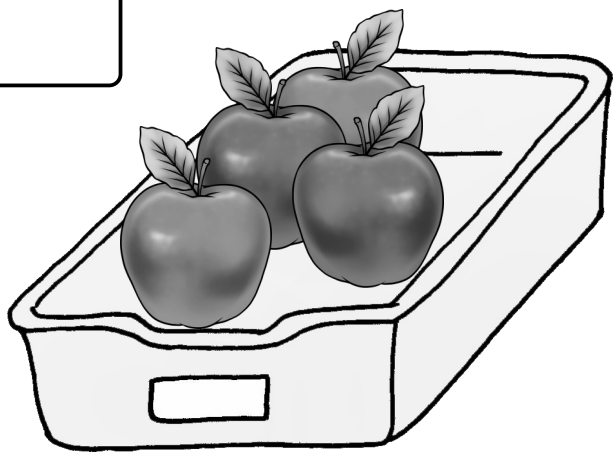

Klasse 1

In diesem Heft kannst du lernen, schnell Mengen zu erkennen.

Arbeite sauber und ordentlich!

Das Heft musst du bei der Lehrerin abgeben.

Die 0 schreiben

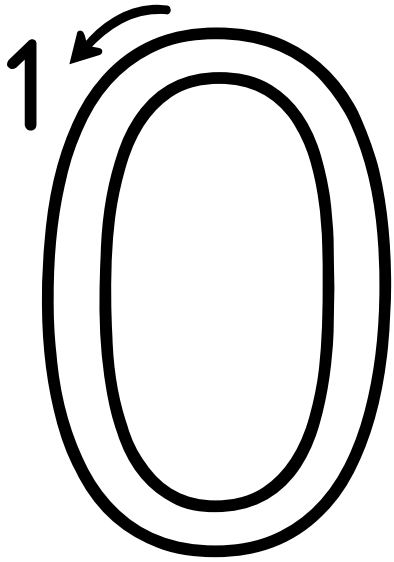

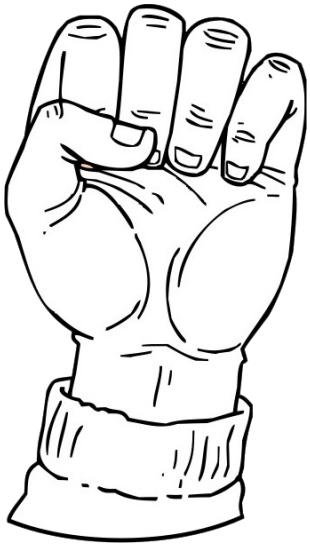

Spure zuerst die große Null fünfmal mit verschiedenen Farben nach!
Schreibe dann die Null, zuerst mit Hilfe der Punkte und dann ganz alleine!

0	0	0	0	0	0	0	0
0	0	0	0				

0	0	0	0	0	0	0	0	0	0	0	0
0	0	0	0	0	0	0					
0	0	0	0	0	0						
0	0	0									

Hier hat jemand die Nullen angeknabbert. Repariere sie mit deinem Bleistift!

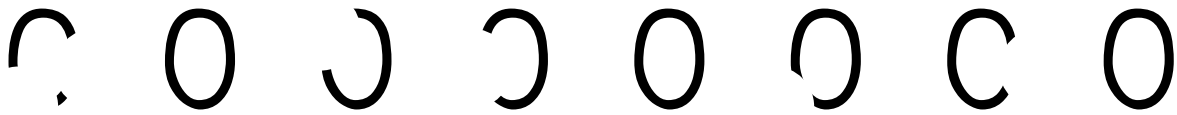

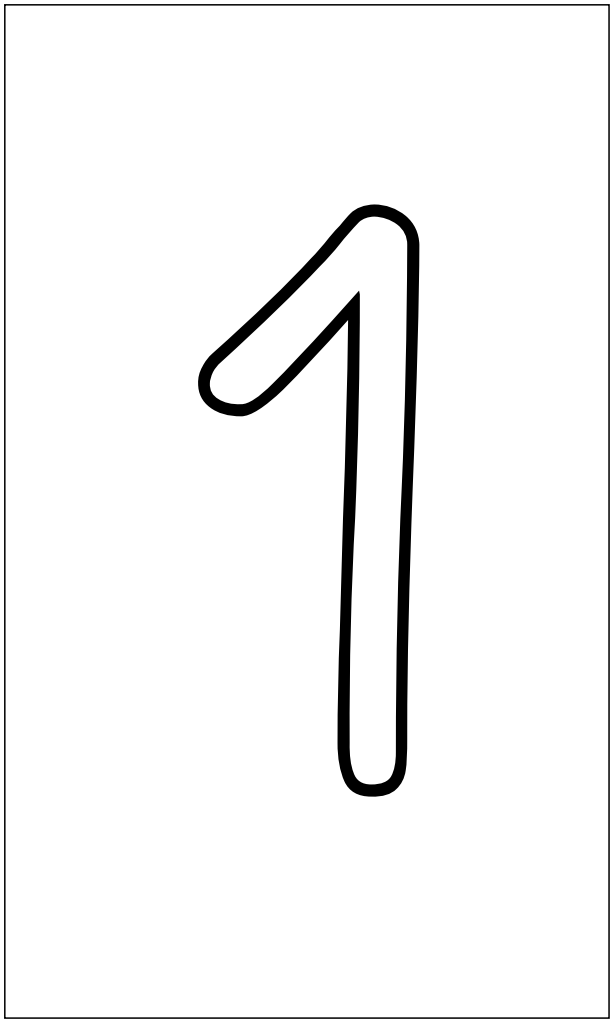

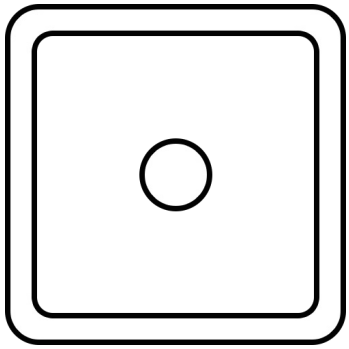

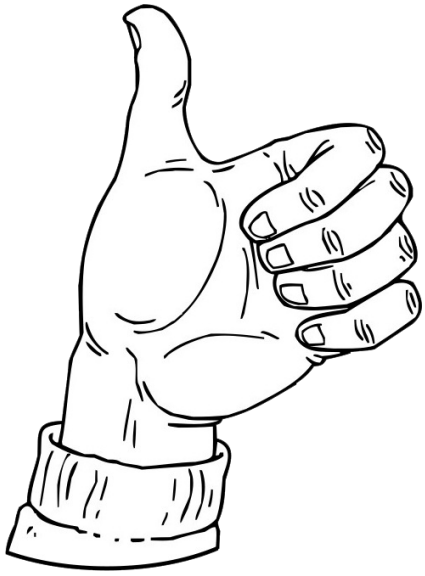

1 oder mehr? Male alle Bilder aus, die 1 Ding zeigen!

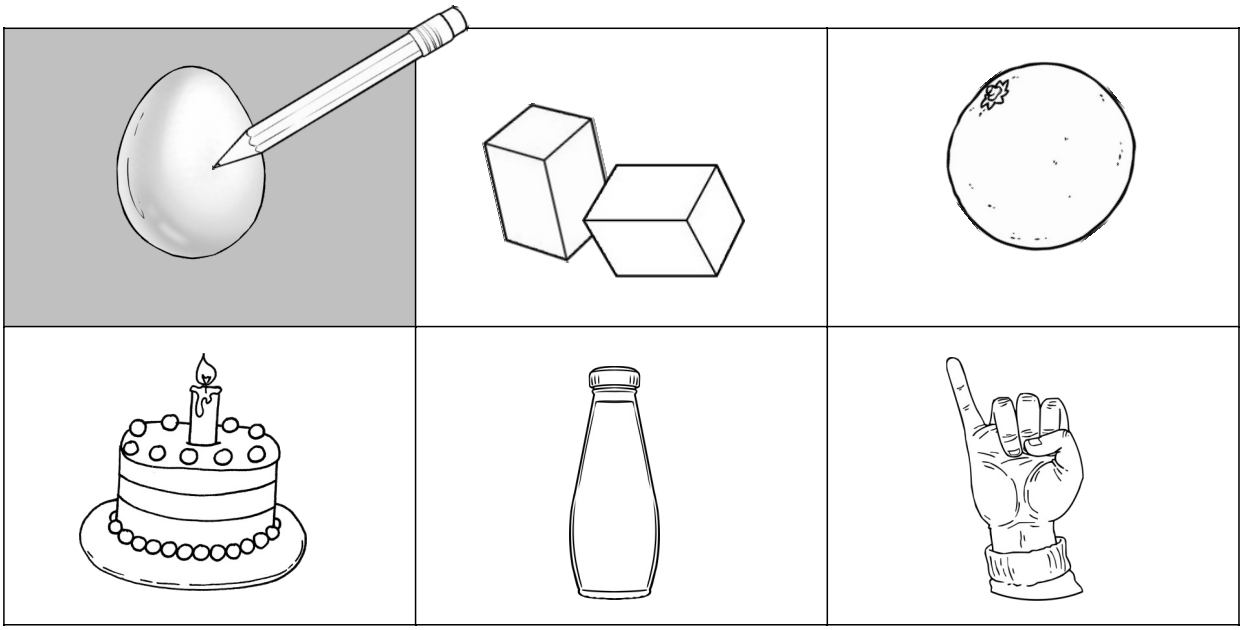

Die 1 schreiben

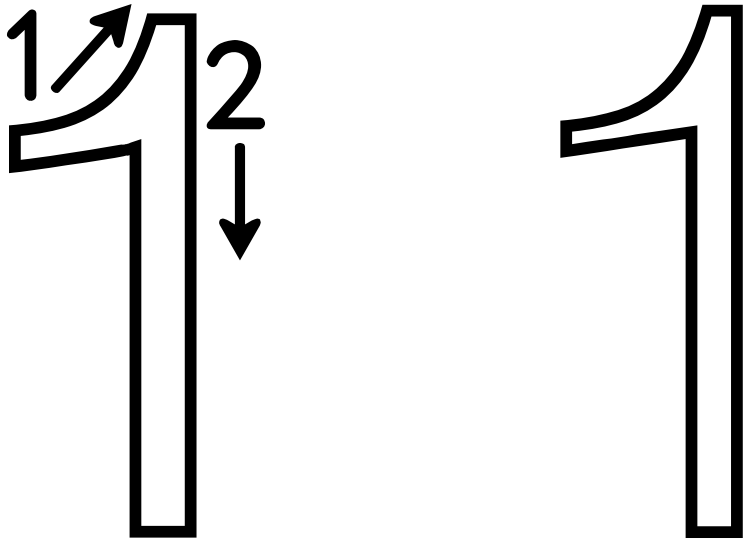

Spure zuerst die großen Einsen fünfmal mit verschiedenen Farben nach!
Schreibe dann die Zahlen, zuerst mit Hilfe der Punkte und dann ganz alleine!

1	1	1	1	1	1	1	1
1	1						

1	1	1	1	1	1	1	1	1	1	1	1
1	1	1	1	1	1	1	1	1			
0	1	0	1								
1	0	1	0								

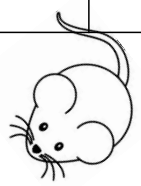

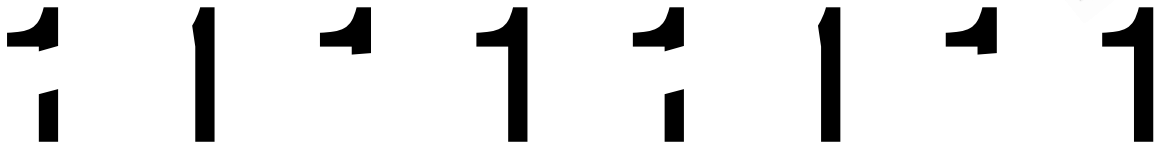

Hier hat jemand die Einsen angeknabbert.
Repariere sie mit deinem Bleistift!

2

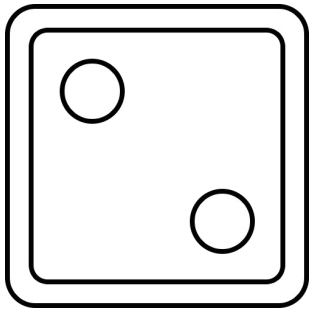

=

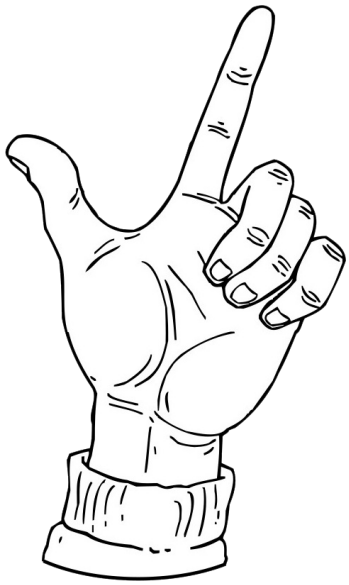

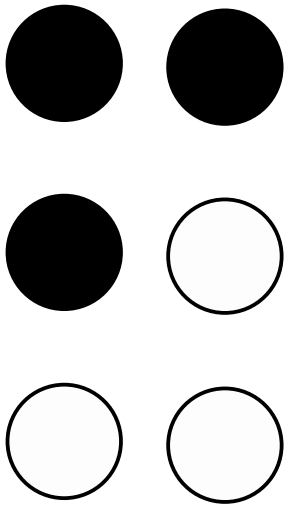

	+	
	+	
	+	

Die 2 schreiben

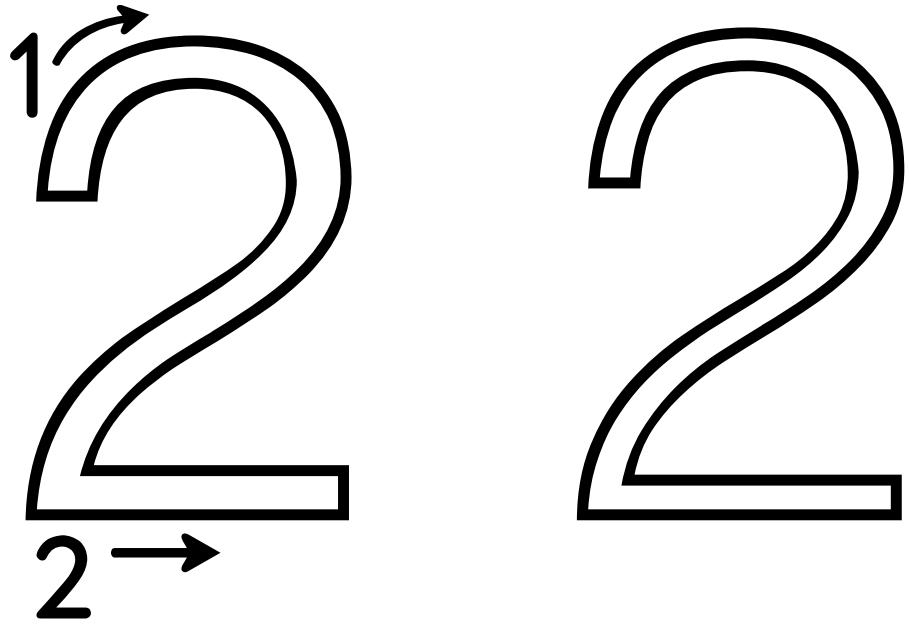

Spure zuerst die großen Zweien fünfmal mit verschiedenen Farben nach!
Schreibe dann die Zahlen, zuerst mit Hilfe der Punkte und dann ganz alleine!

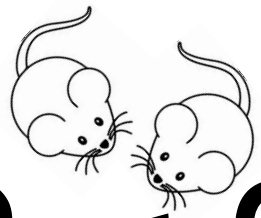

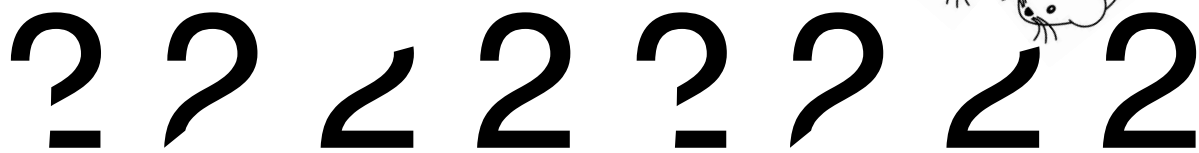

2	2	2	2	2	2	2	2
2	2						

2	2	2	2	2	2	2	2	2	2	2	2
2	2	2	2	2	2	2	2	2	2	2	2
1	2	1	2								
2	1	2	1								

Hier hat jemand die Zweien angeknabbert.
Repariere sie mit deinem Bleistift!

Immer 2

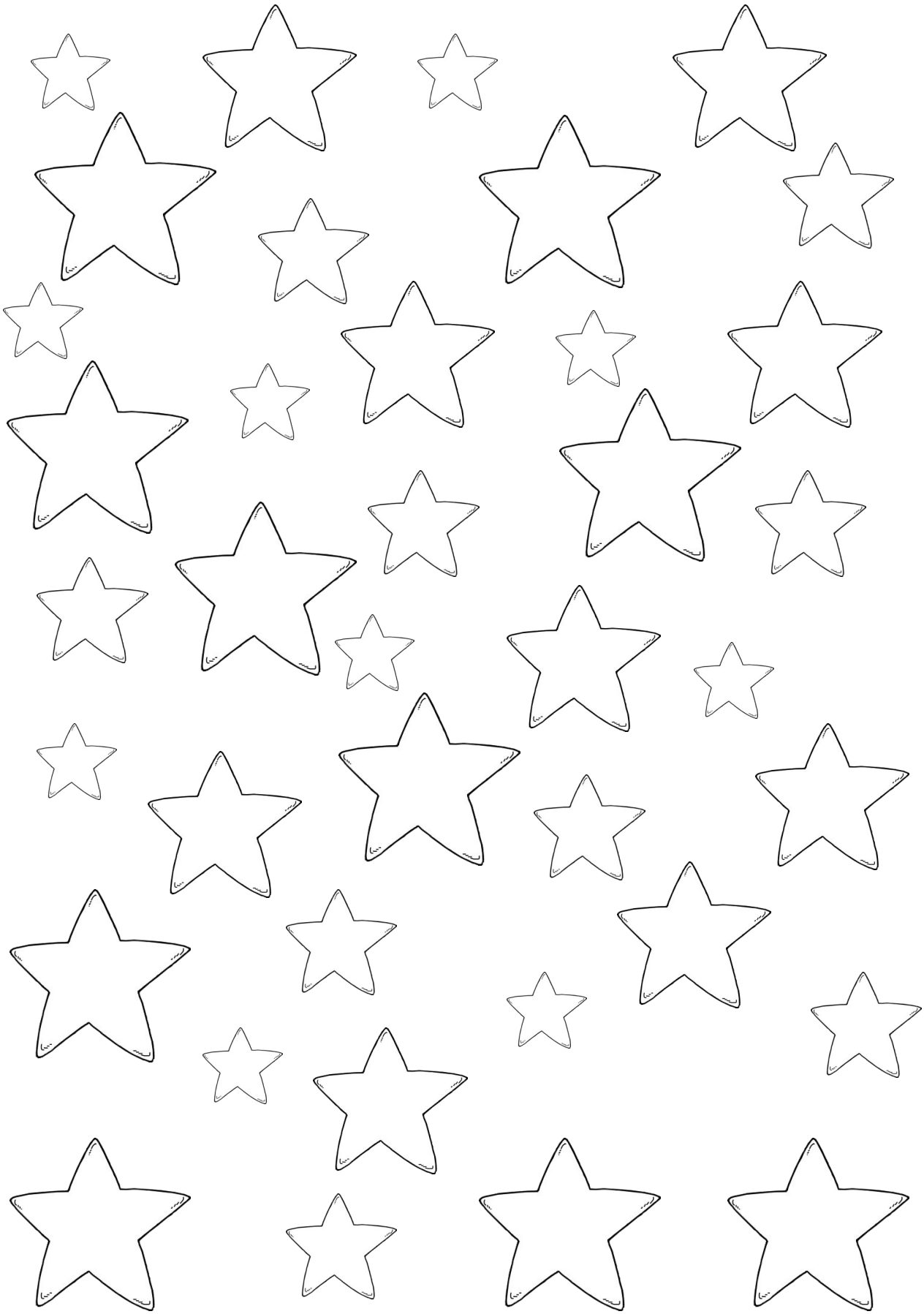

Kreise immer 2 Sterne ein! Verwende für jeden Kreis eine andere Farbe!

1 oder 2 Monster? Schreibe!

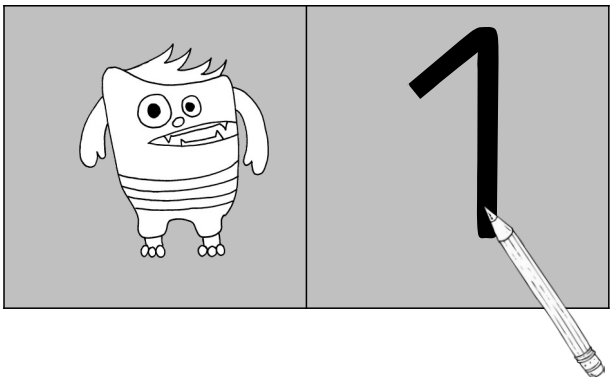

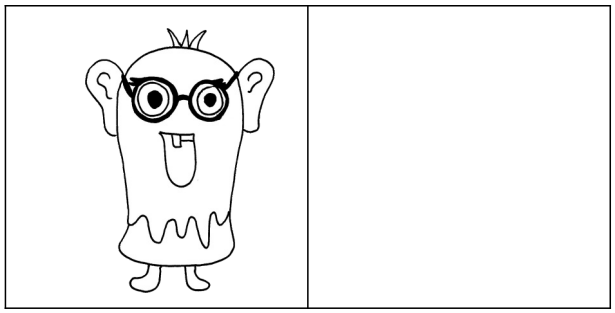

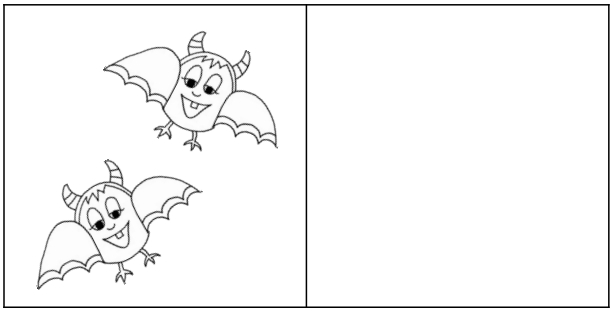

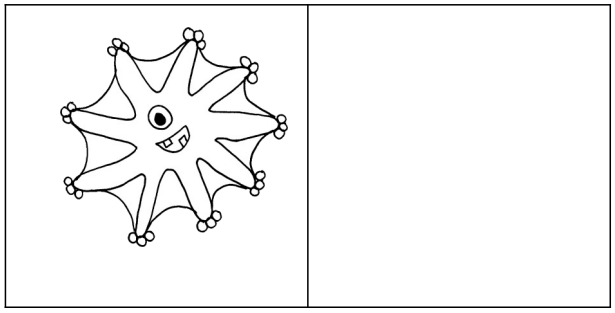

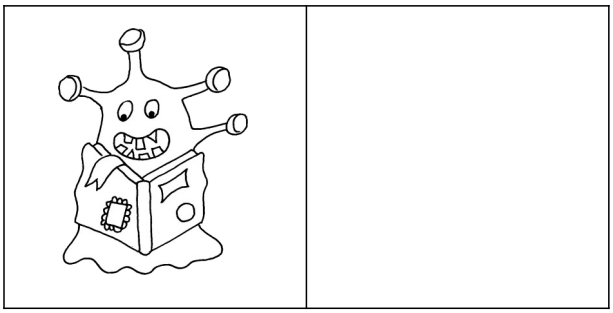

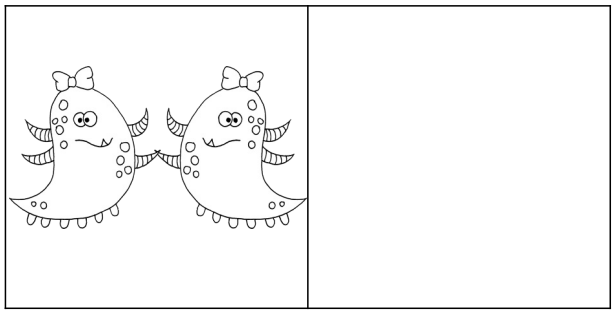

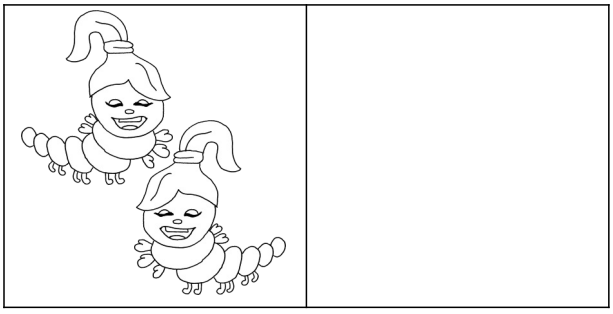

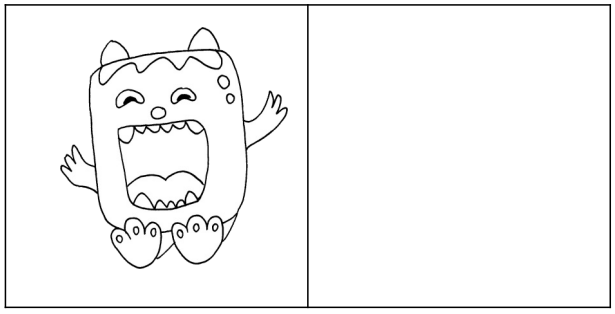

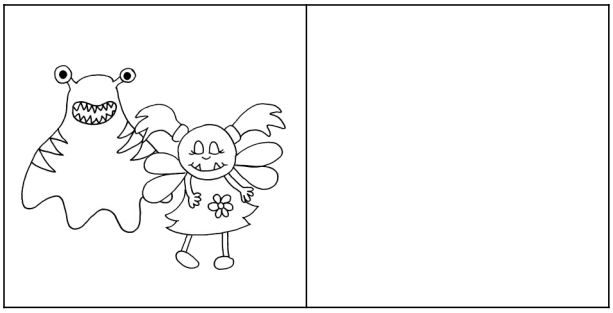

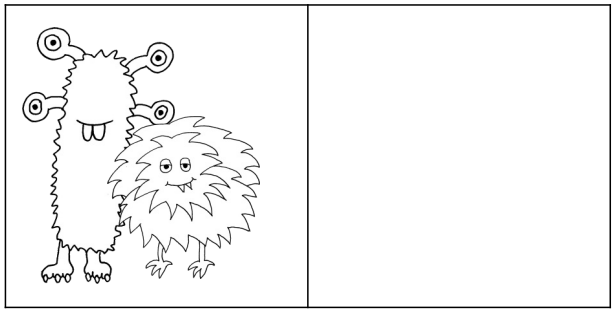

3

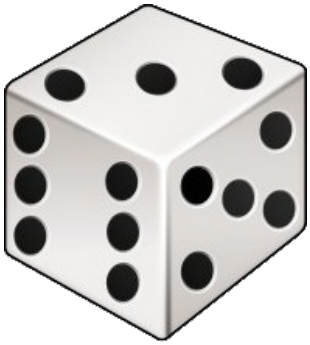

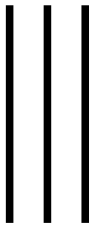

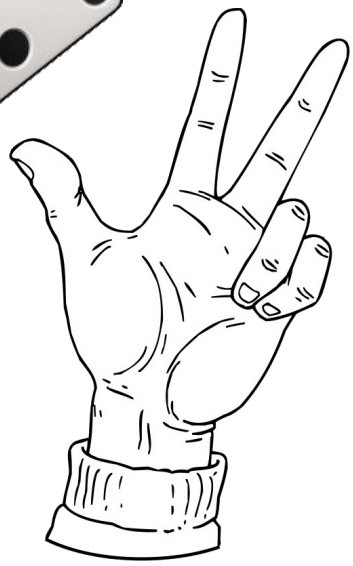

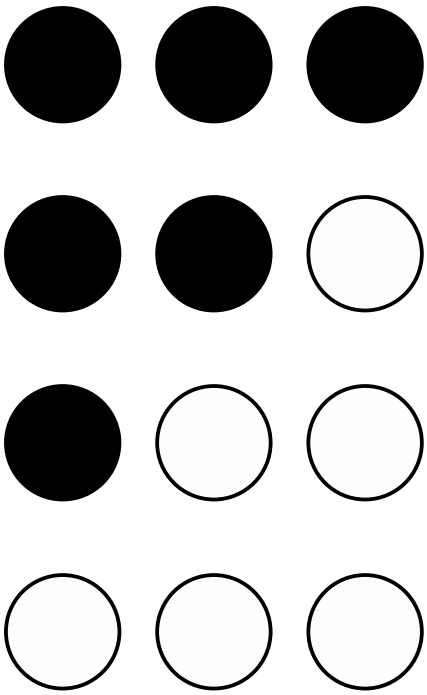

	+	
	+	
	+	
	+	

Die 3 schreiben

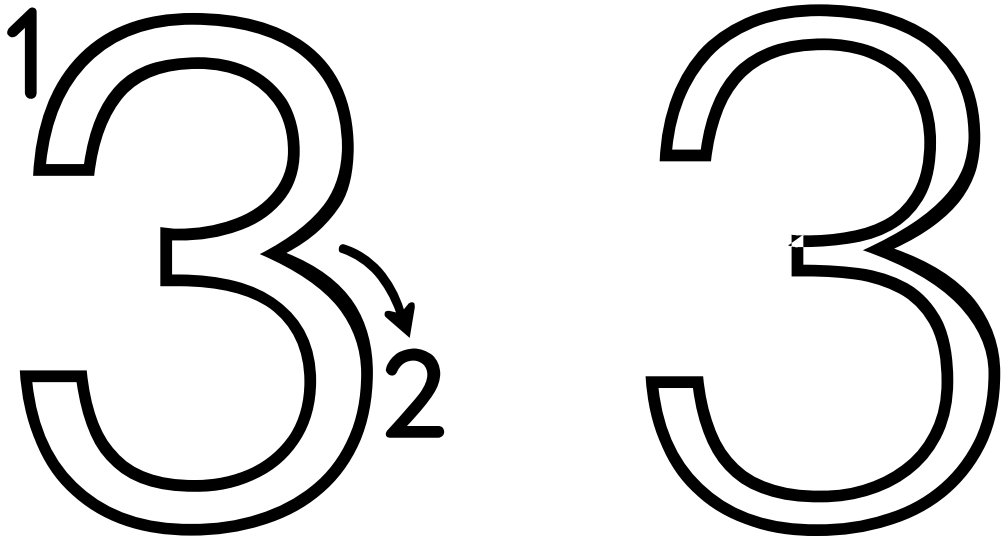

Spure zuerst die großen Dreien fünfmal mit verschiedenen Farben nach!
Schreibe dann die Zahlen, zuerst mit Hilfe der Punkte und dann ganz alleine!

3	3	3	3	3	3	3	3
3	3						

3	3	3	3	3	3	3	3	3	3	3	3
3	3	3	3	3	3	3	3	3	3	3	3
3											
3											

Hier hat jemand die Dreien angeknabbert.
Repariere sie mit deinem Bleistift!

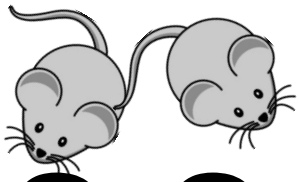

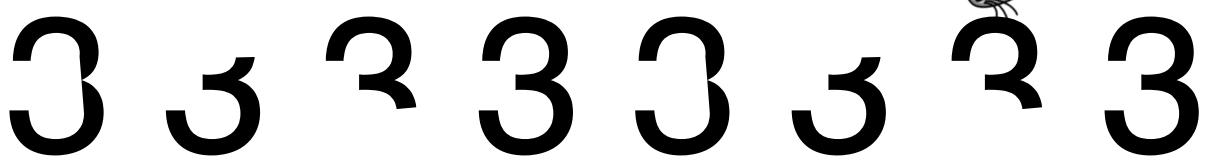

Immer 3

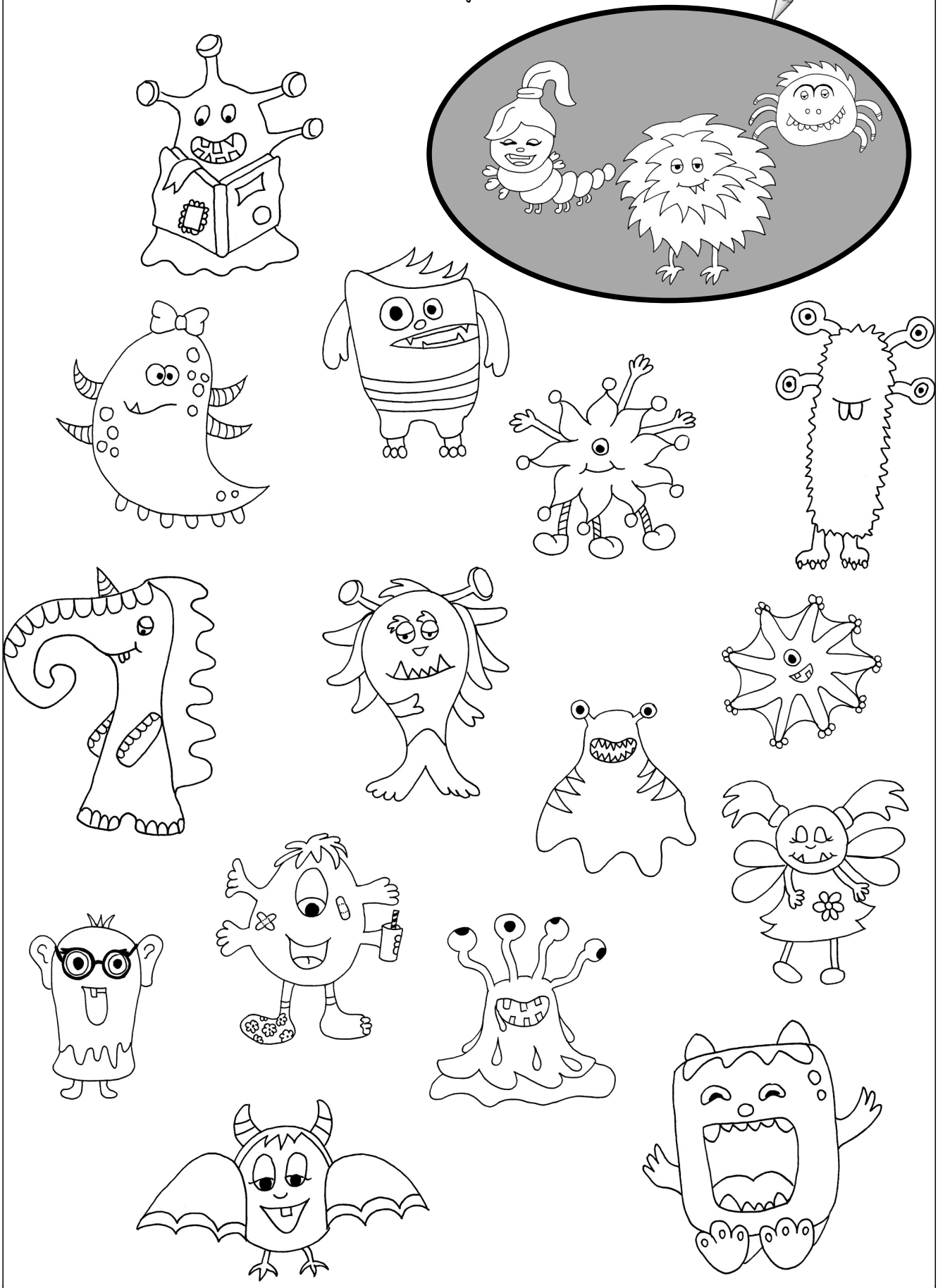

Kreise immer 3 Monster ein! Verwende für jeden Kreis eine andere Farbe!

Zähle und schreibe die richtige Zahl in die Tabelle!

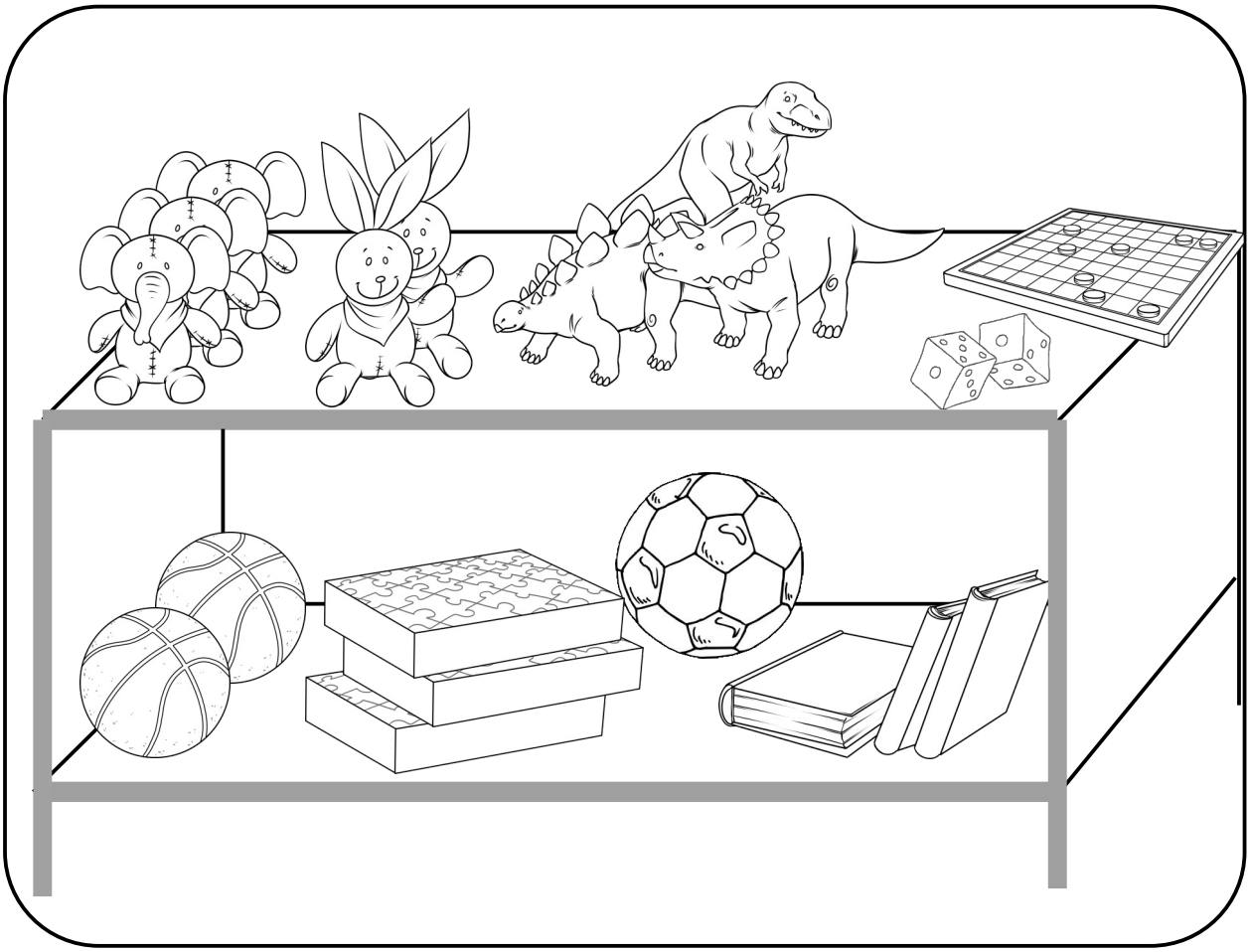

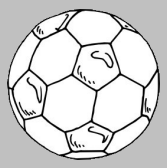	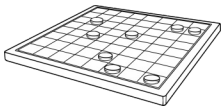	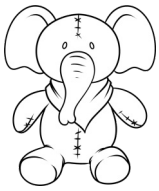	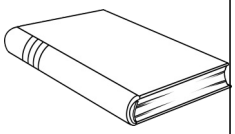	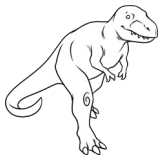 Dinos
1				

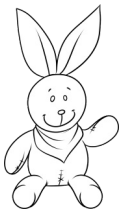	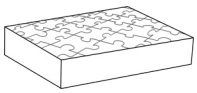	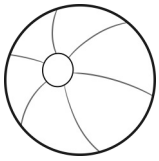	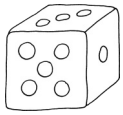	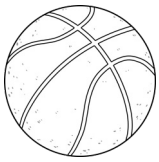

Gleich viele

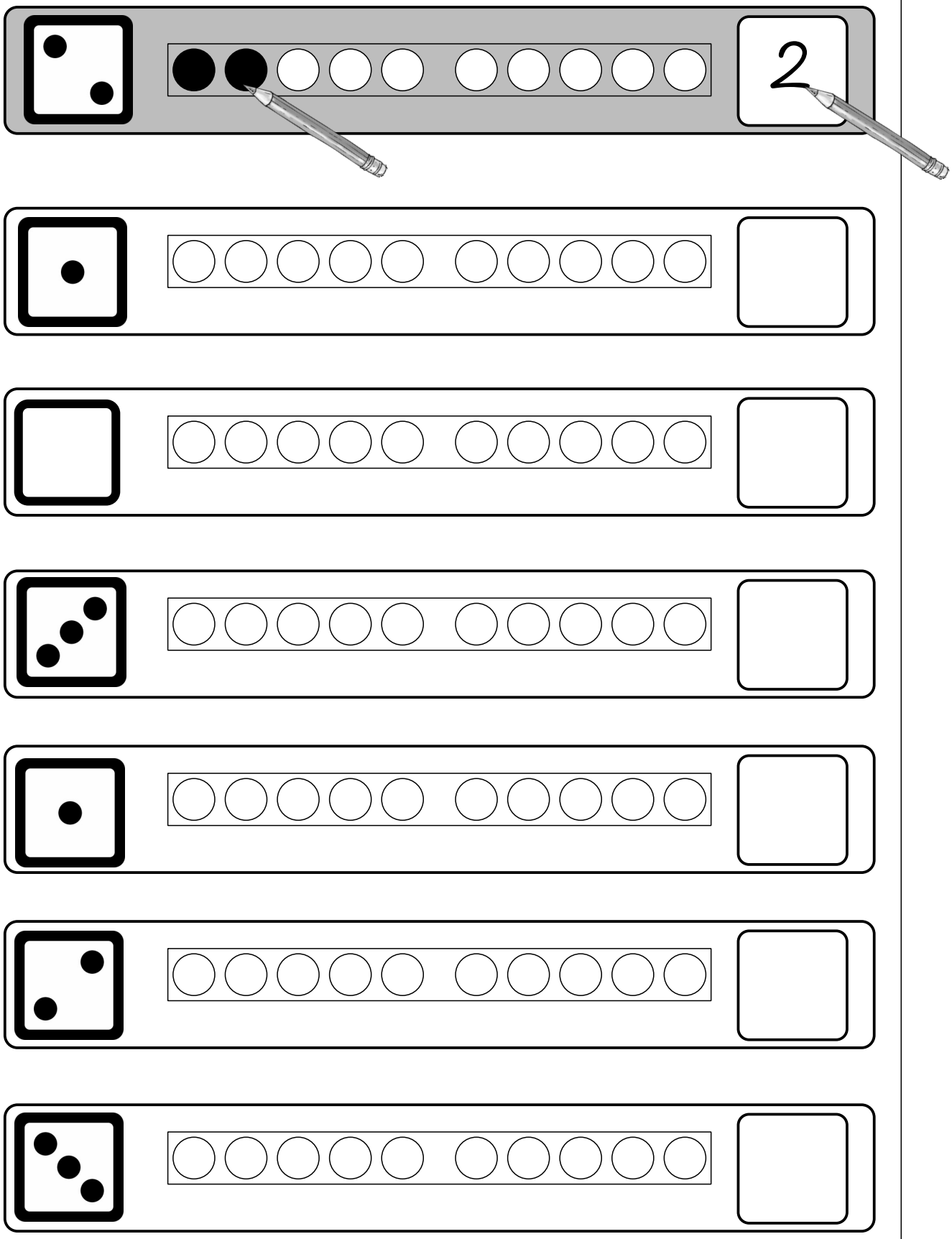

Auf jedem Würfel siehst du Punkte. Male immer genau so viele Punkte in das Zehner-Feld daneben!

Stemple die passende Anzahl!

1	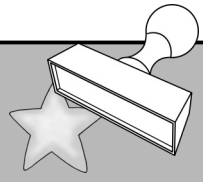
3	
2	
1	
3	
0	
1	
2	

4

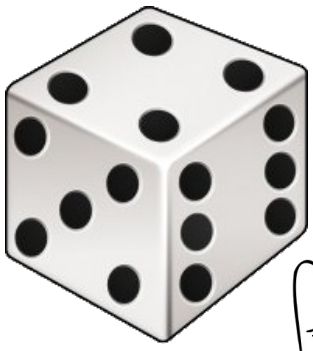

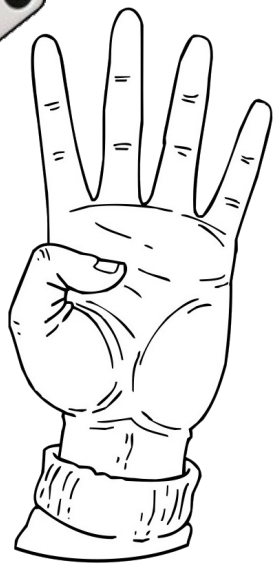

||||

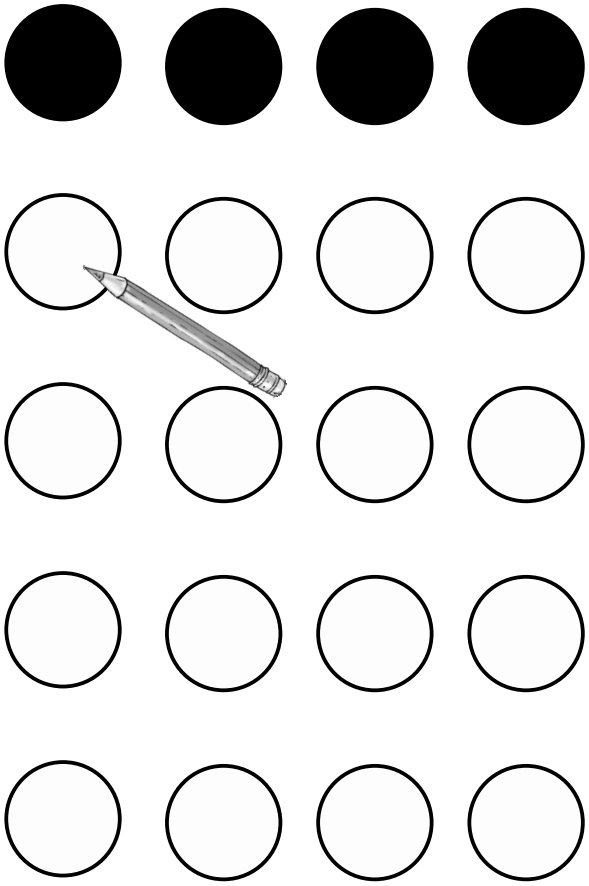

4	+	0
3	+	1
2	+	2
1	+	3
0	+	4

Die 4 schreiben

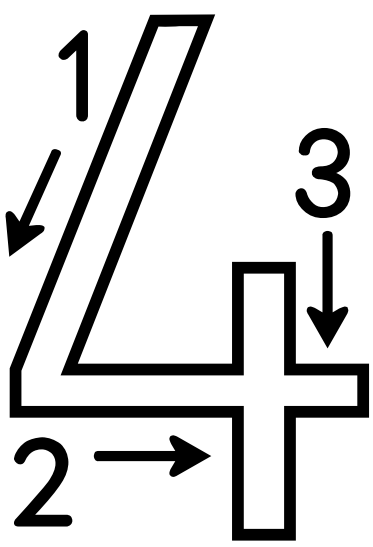

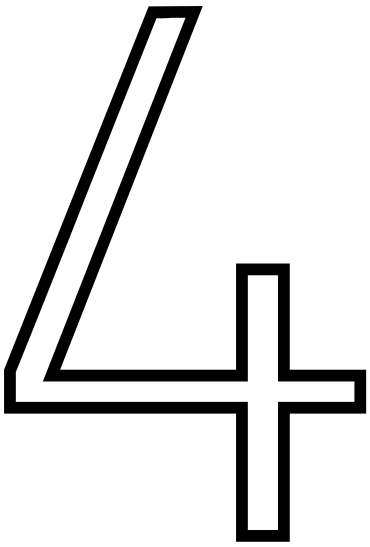

Spure zuerst die großen Vieren fünfmal mit verschiedenen Farben nach!
Schreibe dann die Zahlen, zuerst mit Hilfe der Punkte und dann ganz alleine!

4	4	4	4	4	4	4	4
4	3	4	3				

4	4	4	4	4	4	4	4	4	4	4	4
4	4	4	4	4	4	4					
1	2	3	4	1	2						
4	3	4	3	4							

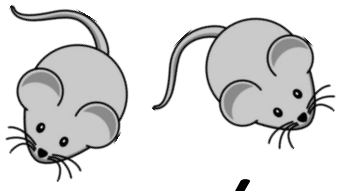

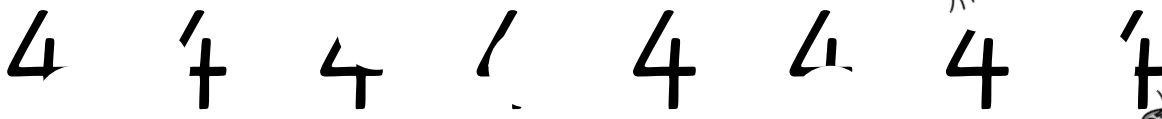

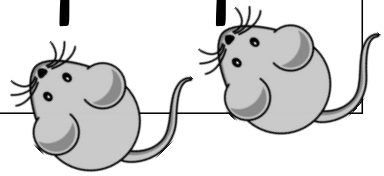

Hier hat jemand die Vieren angeknabbert.
Repariere sie mit deinem Bleistift!

Immer 4

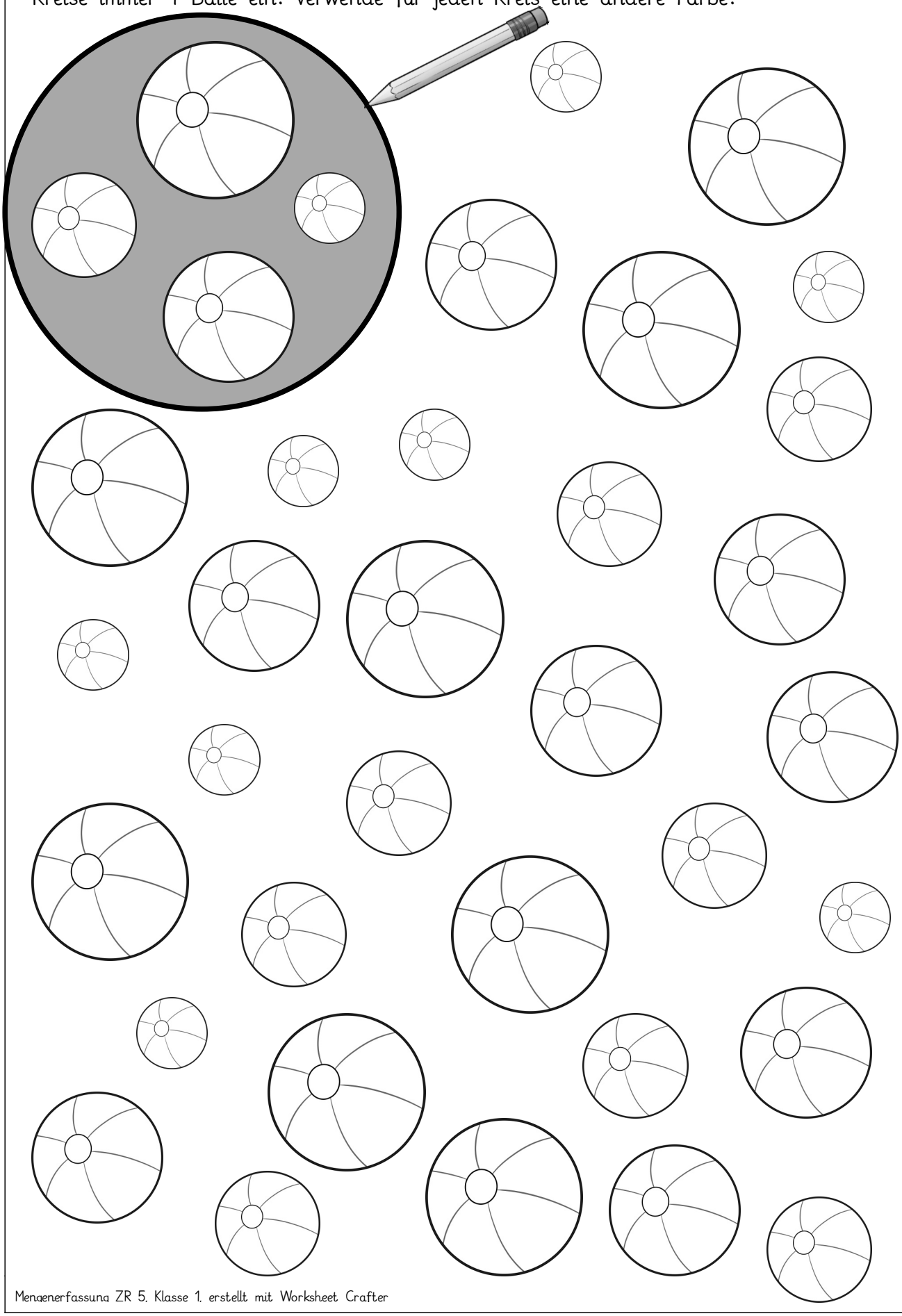

Kreise immer 4 Bälle ein! Verwende für jeden Kreis eine andere Farbe!

Zähle und schreibe die richtige Zahl in die Tabelle!

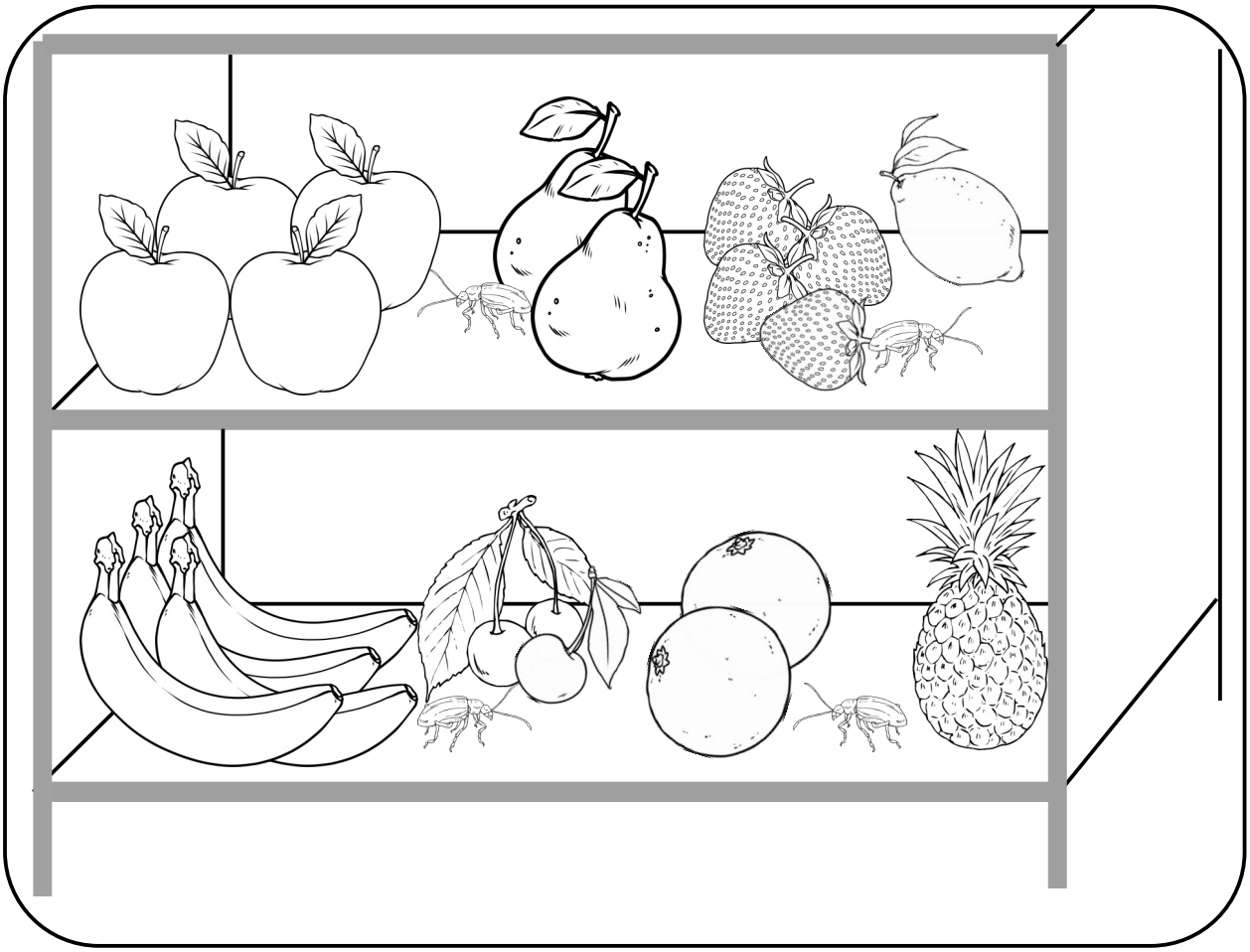

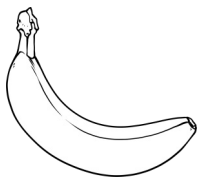	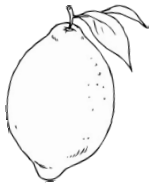	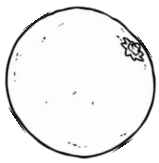	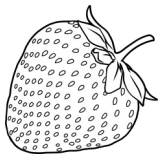	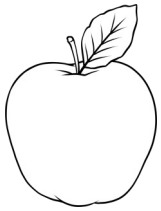

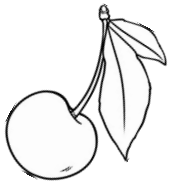	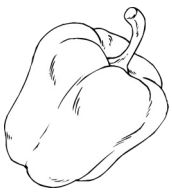	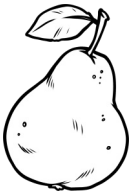	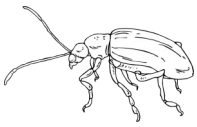	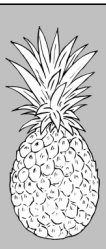
				1

Gleich viele

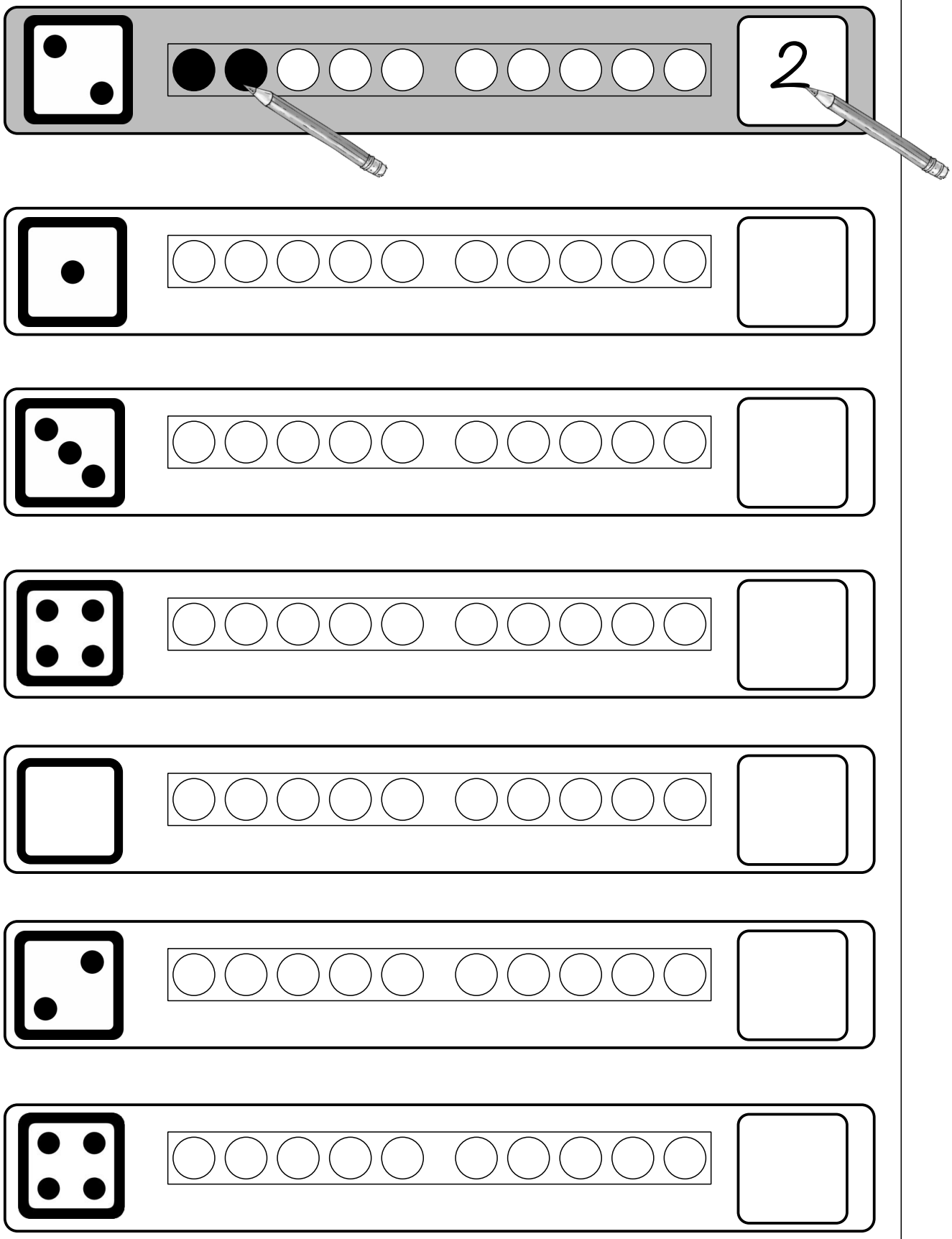

Auf jedem Würfel siehst du Punkte. Male immer genau so viele Punkte in das Zehner-Feld daneben!

5

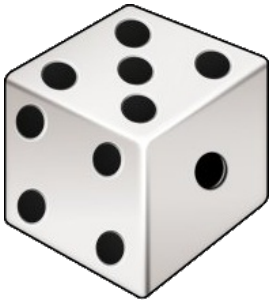

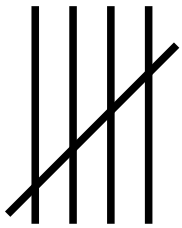

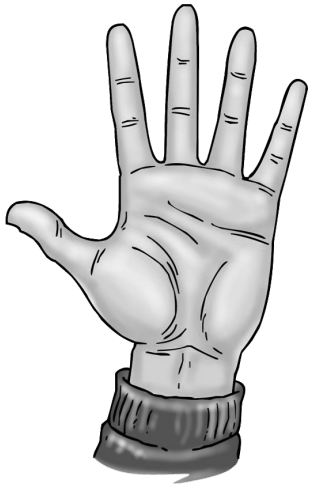

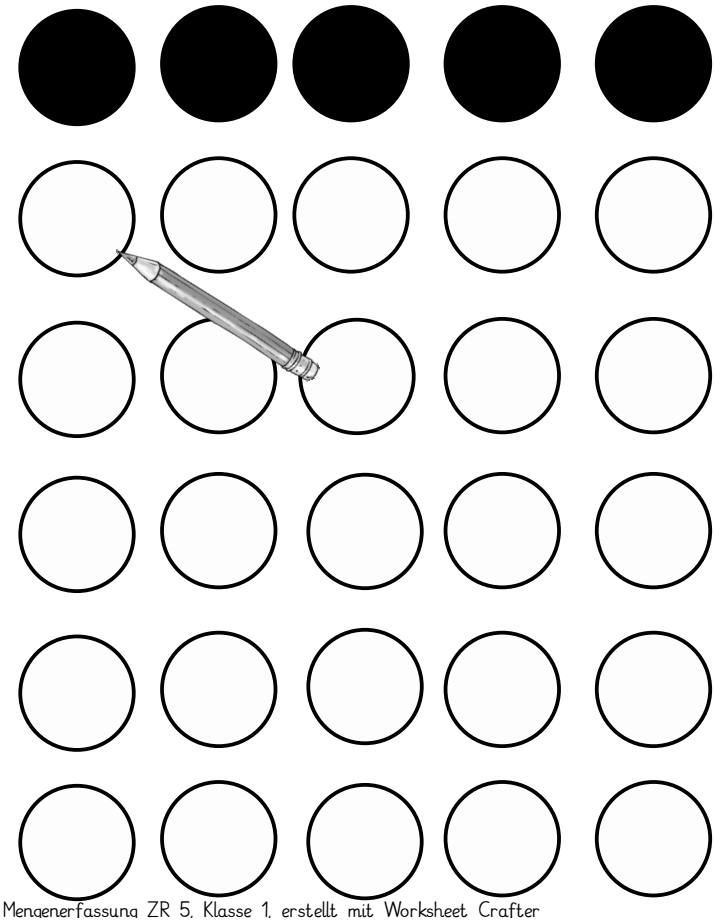

5	+	0
4	+	1
3	+	2
2	+	3
1	+	2
0	+	3

Die 5 schreiben

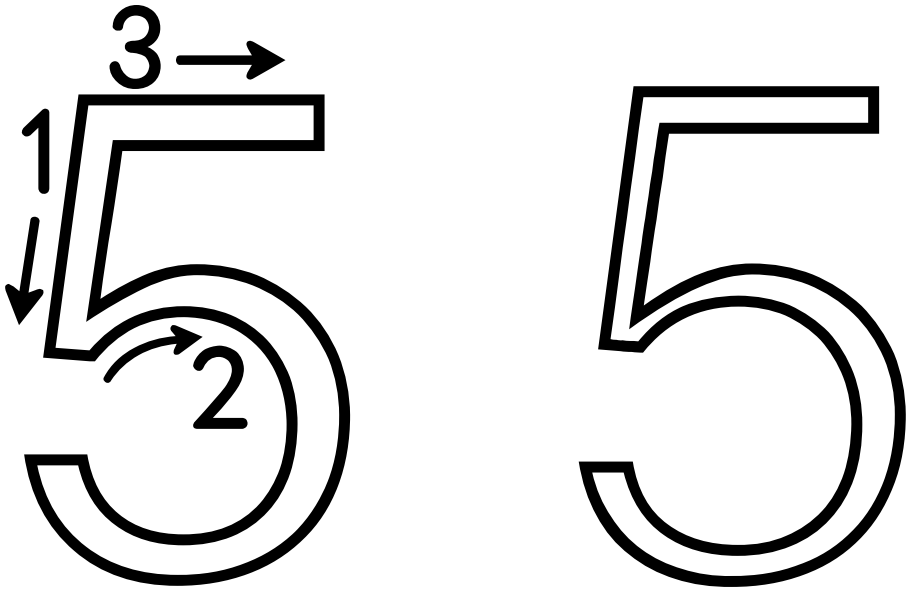

Spure zuerst die großen Fünfen fünfmal mit verschiedenen Farben nach!
Schreibe dann die Zahlen, zuerst mit Hilfe der Punkte und dann ganz alleine!

5	5	5	5	5	5	5	5
5	4	3	5				

5	5	5	5	5	5	5	5	5	5	5	5
5	5	5	5	5	5	5					
1	2	3	4	5	1						
5	4	5	4	5							

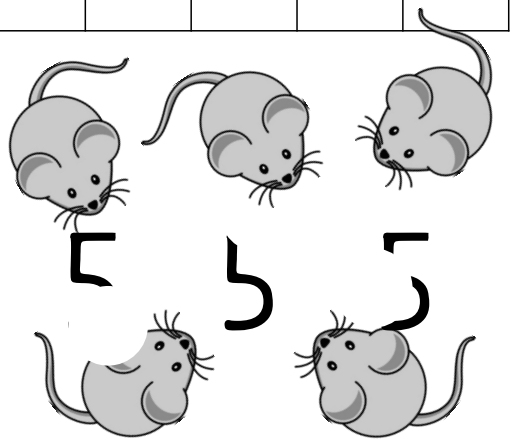

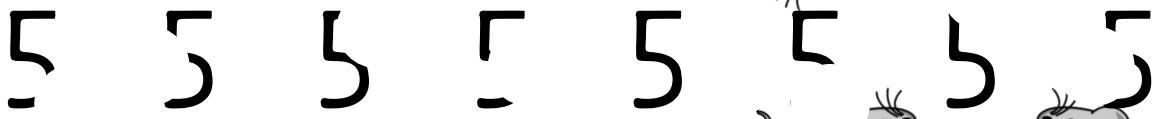

Hier hat jemand die Fünfen angeknabbert.
Repariere sie mit deinem Bleistift!

Immer 5

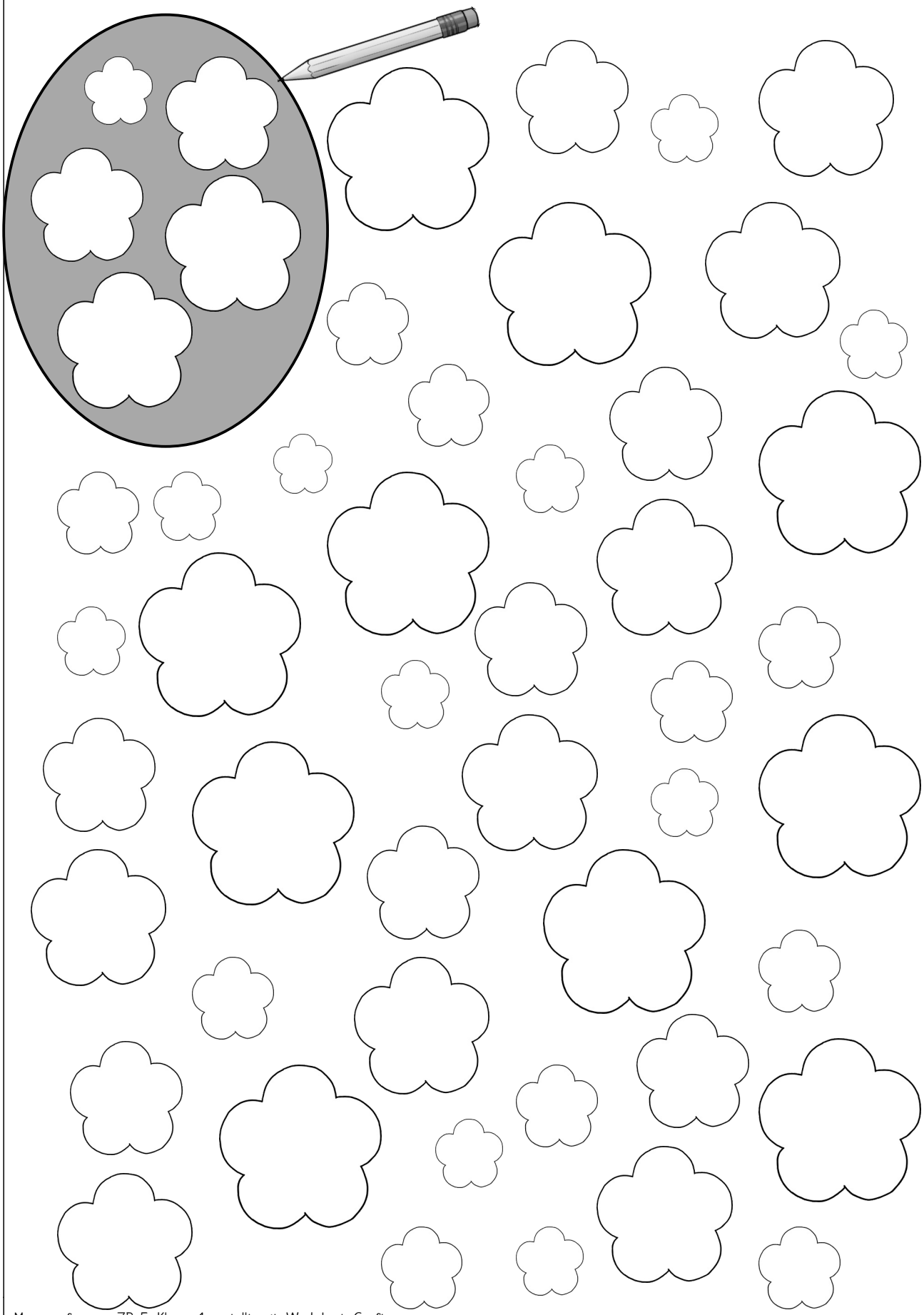

Kreise immer 5 Blumen ein! Verwende für jeden Kreis eine andere Farbe!

Zähle und schreibe die richtige Zahl in die Tabelle!

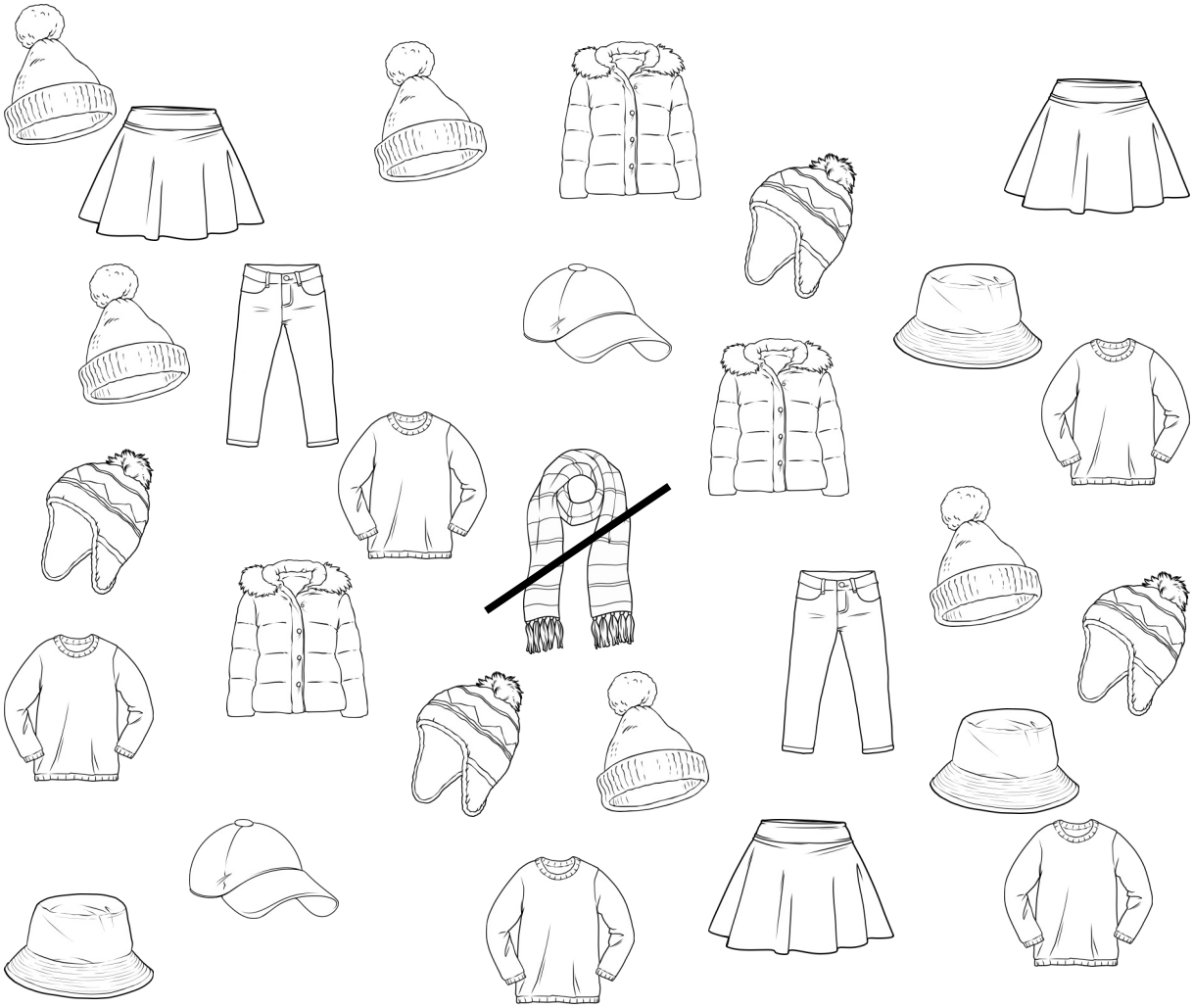

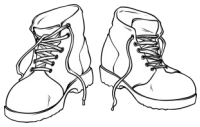	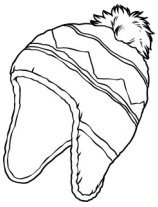	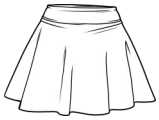	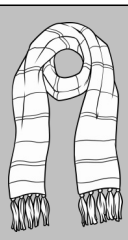	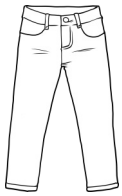
			1	

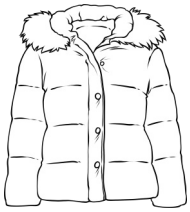	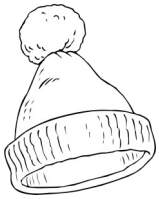	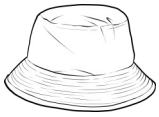	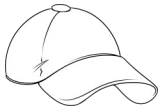	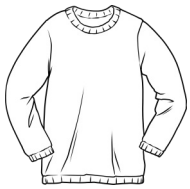

Gleich viele

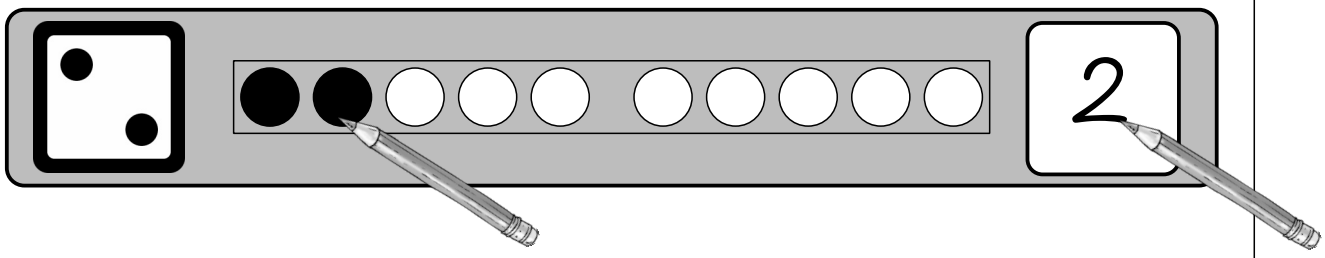

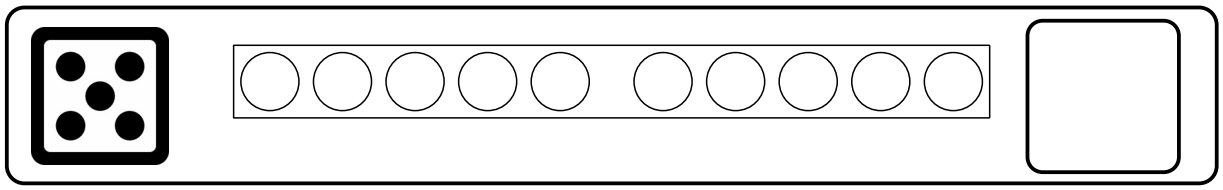

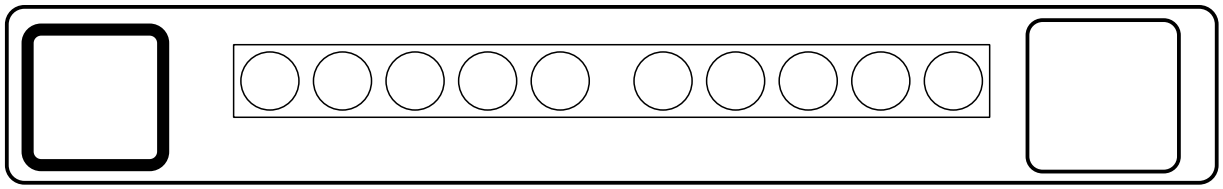

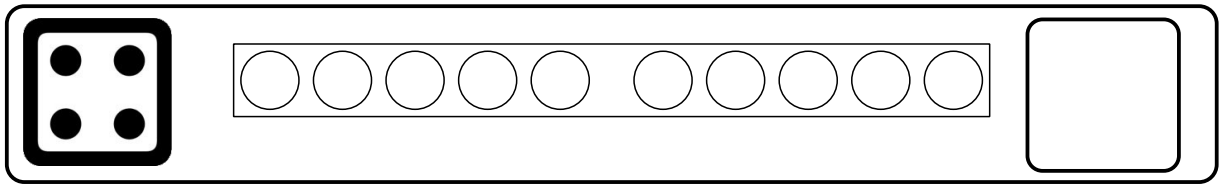

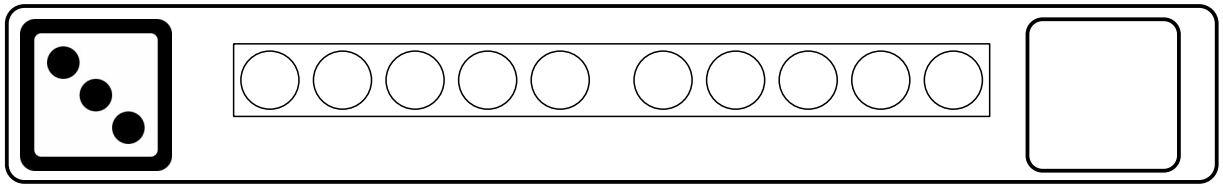

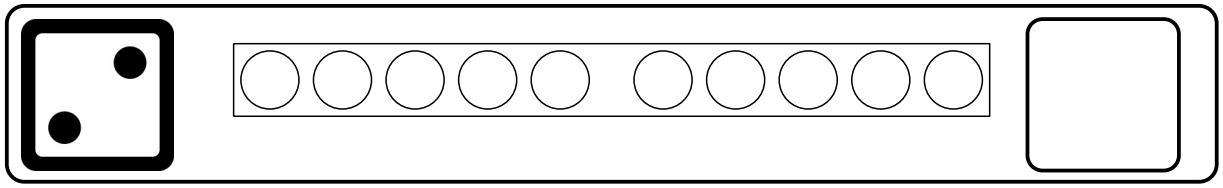

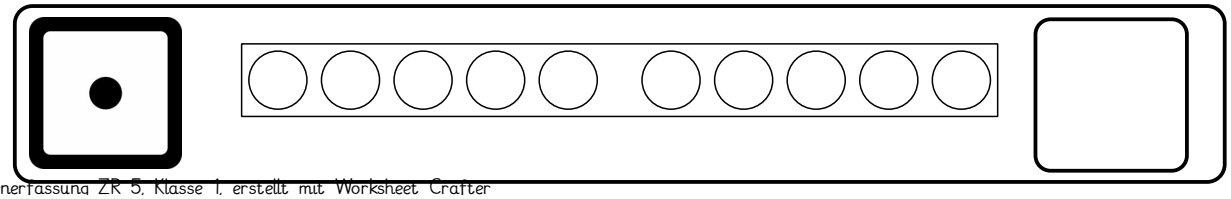

Auf jedem Würfel siehst du Punkte. Male immer genau so viele Punkte in das Zehner-Feld daneben!

Immer einer mehr

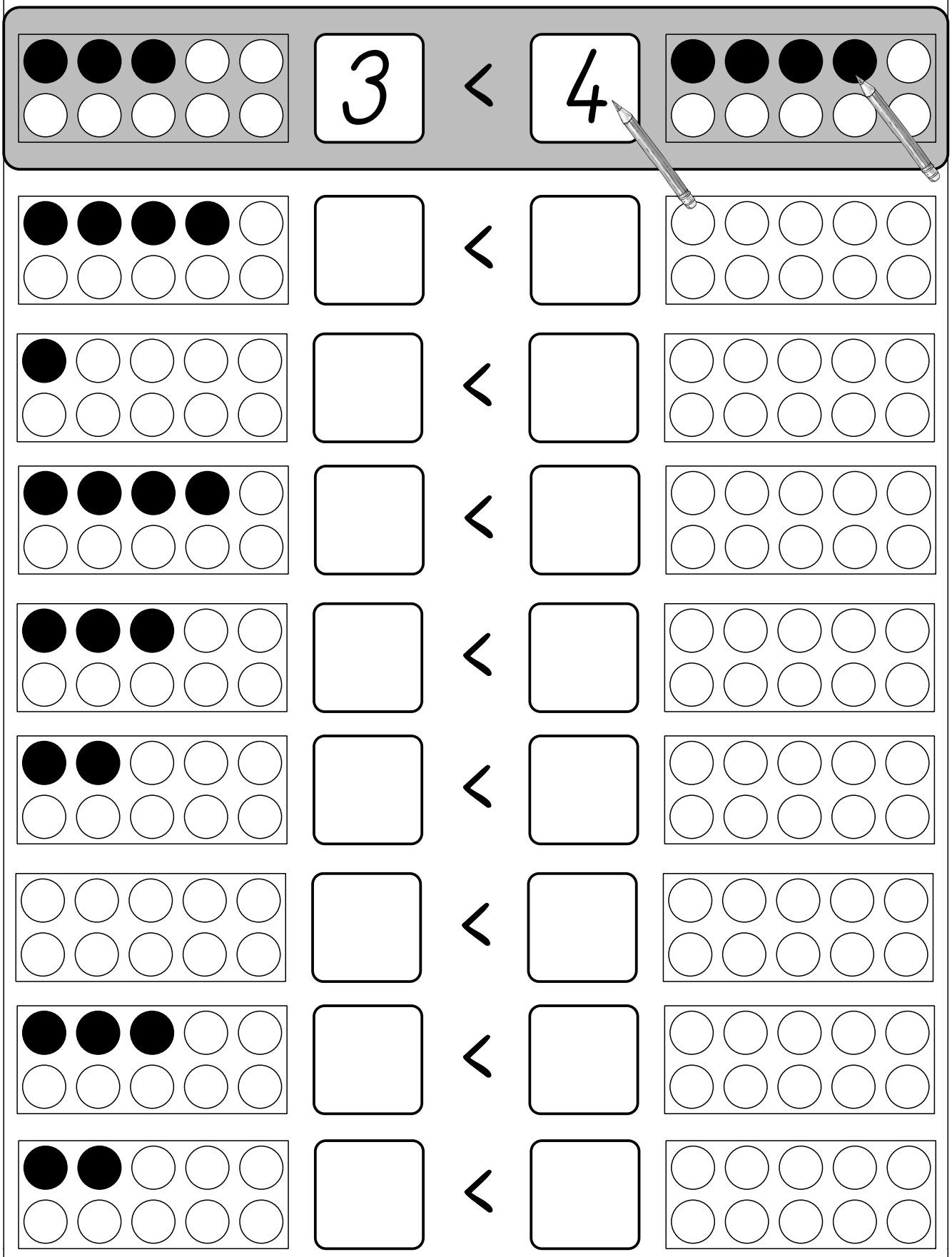

Im linken Zehner-Feld siehst du eine Anzahl Punkte. Zähle sie und schreibe die Zahl.
Im Zehner-Feld daneben sollst du einen Punkt mehr malen. Wie heißt diese Zahl?

Was gehört zusammen?

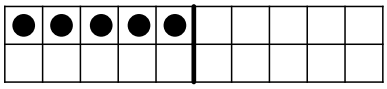

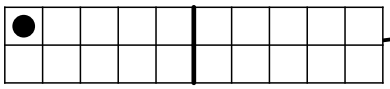

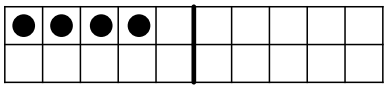

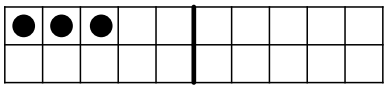

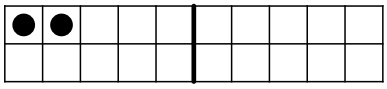

Verbinde die Bilder mit der passenden Zahl!

1

3

4

5

2

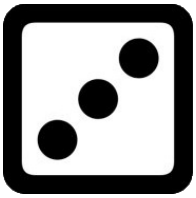

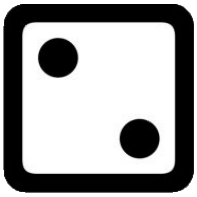

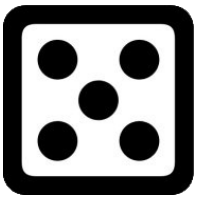

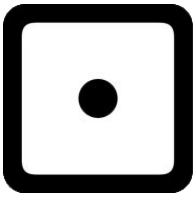

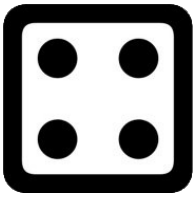

Stemple die passende Anzahl!

2	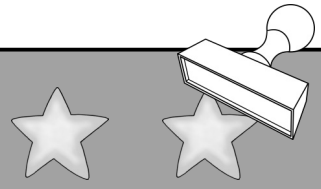
5	
3	
1	
4	
3	
0	
5	

Tiere füttern

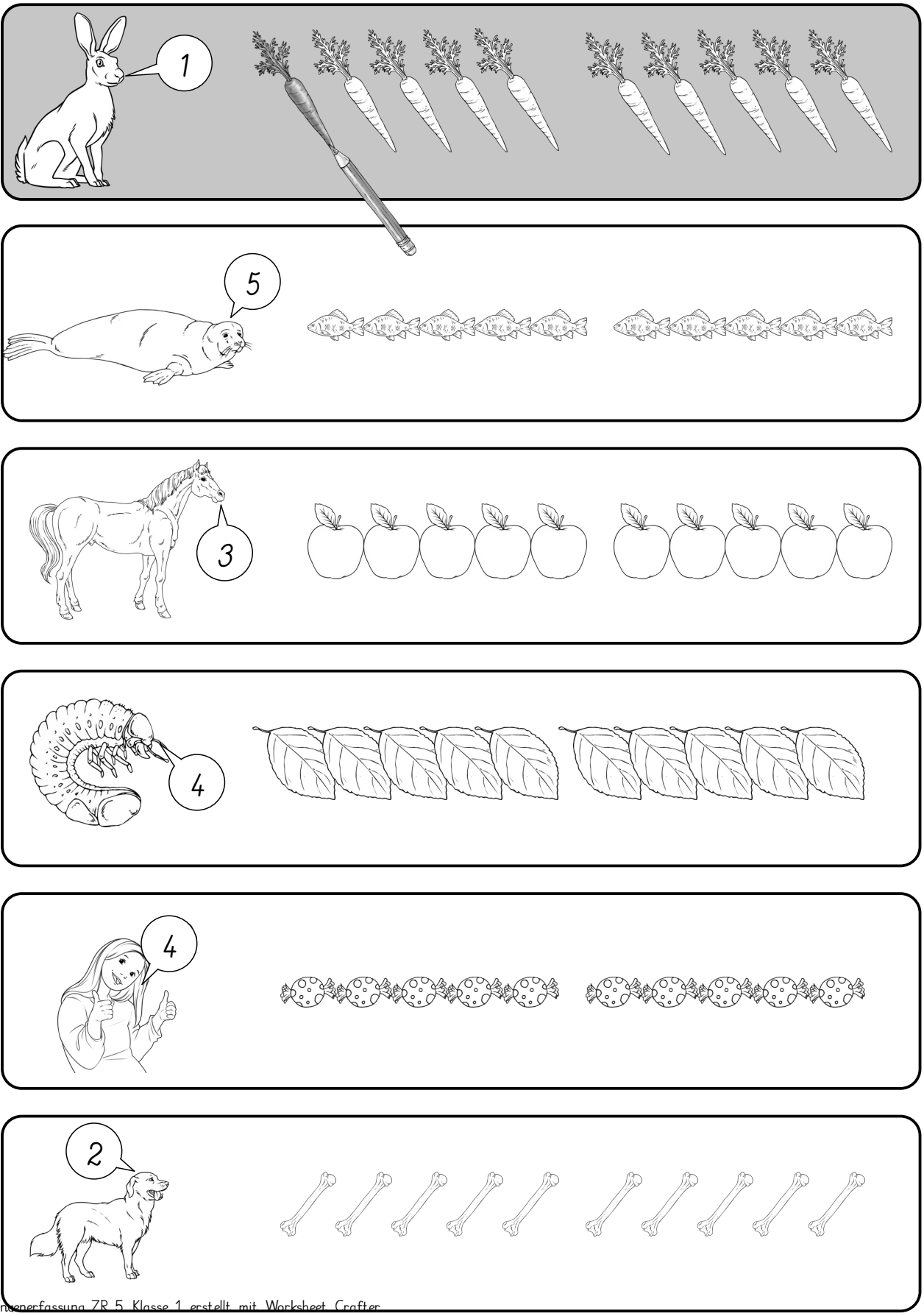

Jedes Tier braucht Futter. Es sagt dir, wie viele es haben möchte. Male die richtige Menge aus!

Klebe oder male die fehlenden Punkte!

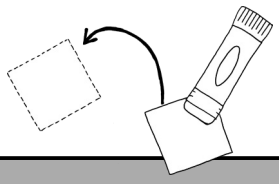

2	● 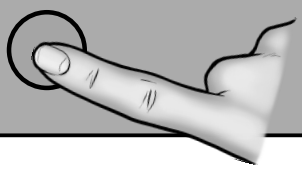
1	●
3	●
4	●
5	●
4	● ●
3	● ●
5	● ●

Immer einer weniger

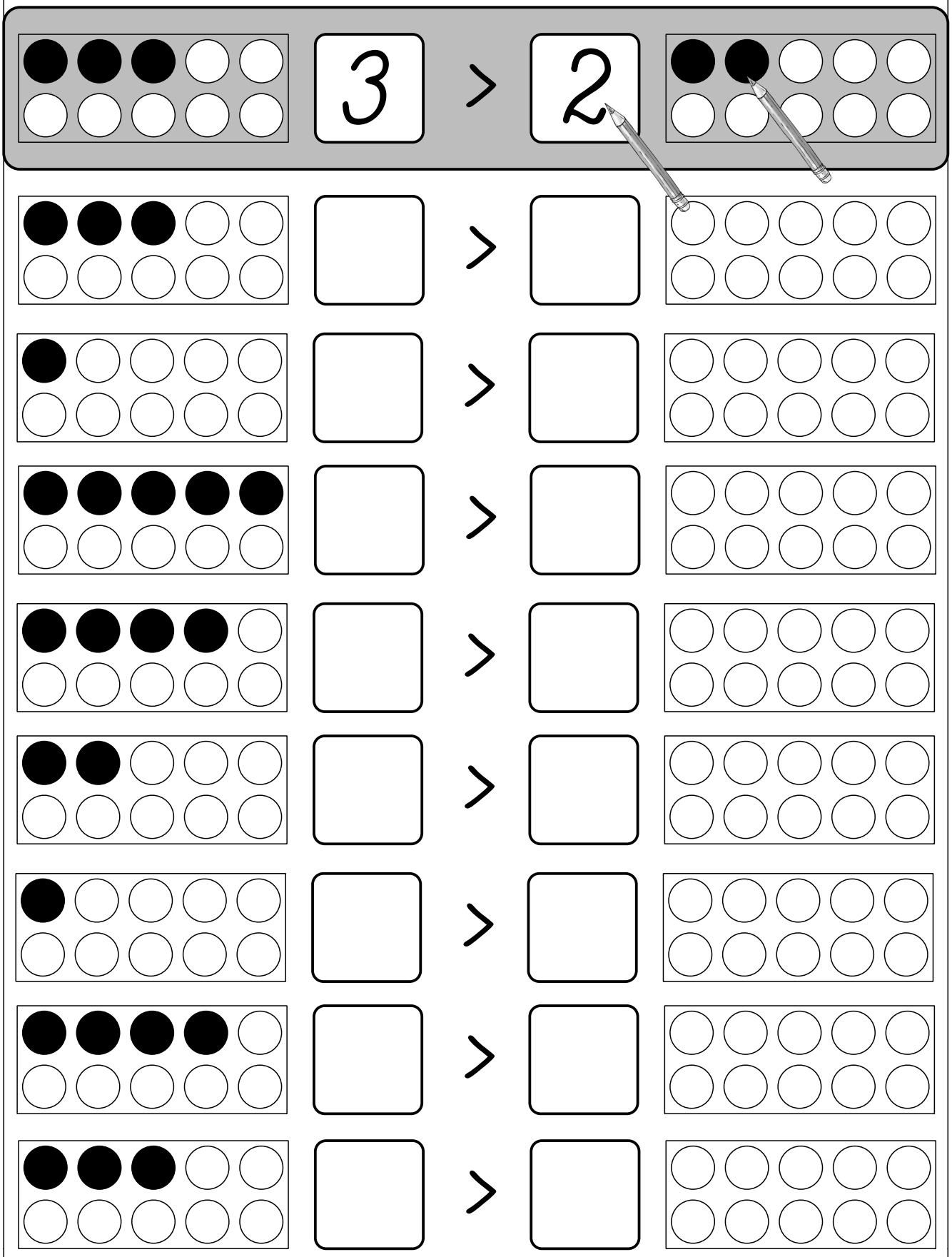

Im linken Zehner-Feld siehst du eine Anzahl Punkte. Zähle sie und schreibe die Zahl.
Im Zehner-Feld daneben sollst du einen Punkt weniger malen. Wie heißt diese Zahl?

Klebe oder male die fehlenden Punkte!

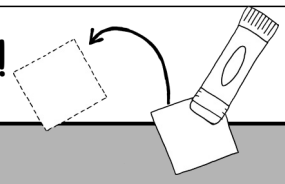

5	●○○○○
3	●
2	●
1	●
4	●
3	●●
5	●●
4	●●